6–2 Name _____

Homework

Write the time on the digital clocks.

1. 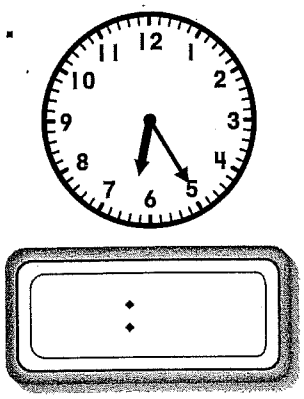
2. 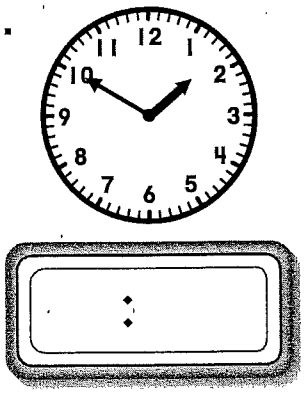
3. 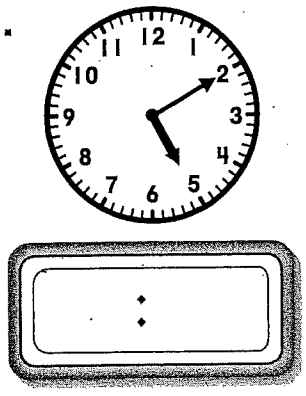
4. 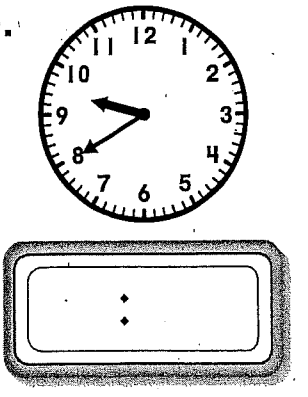

Draw hands on the analog clocks to show the time.

5. 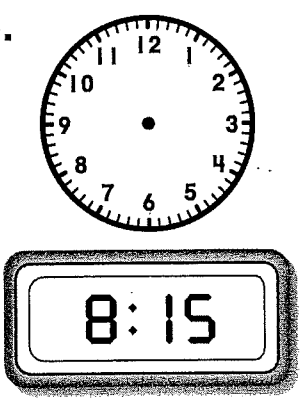

6. 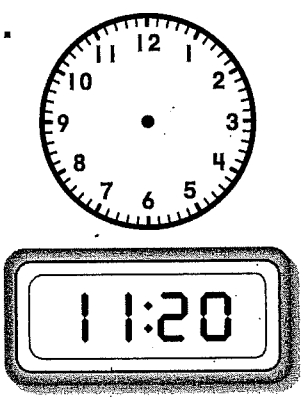

7. 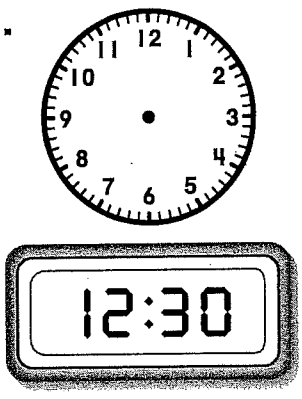

8. 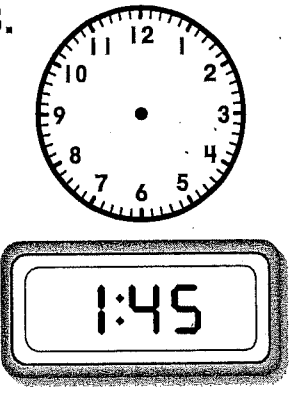

Fill in the answers.

9. 3 fives = _____ **10.** 7 fives = _____ **11.** 4 fives = _____

12. 8 fives = _____ **13.** 2 fives = _____ **14.** 5 fives = _____

15. 1 five = _____ **16.** 6 fives = _____ **17.** 9 fives = _____

18. On the Back Draw a picture of what you were doing at 8:15 this morning. Draw an analog clock showing the time.

Name

Copyright © Houghton Mifflin Company. All rights reserved.